Creating Clocks Name:

Draw the hour and minute hand on the clock so it represents the time shown.

1) 4:30

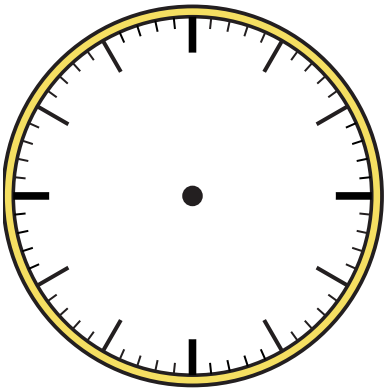

2)

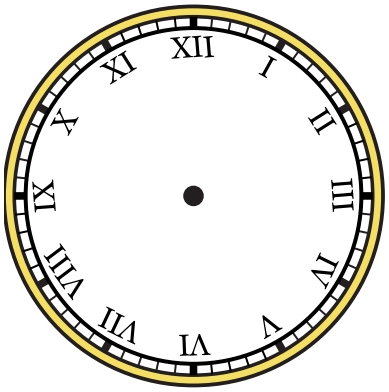

12:00

3) 2:15

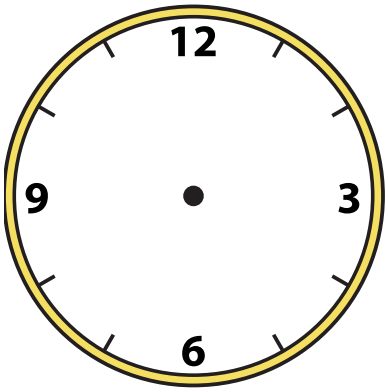

4) 8:00

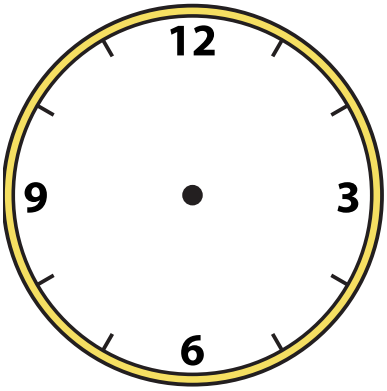

5) 9:15

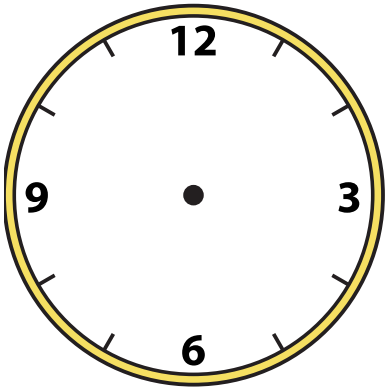

6) 8:45

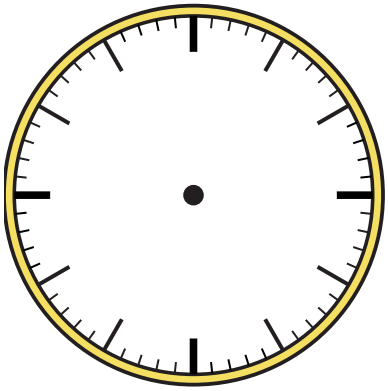

7) 7:15

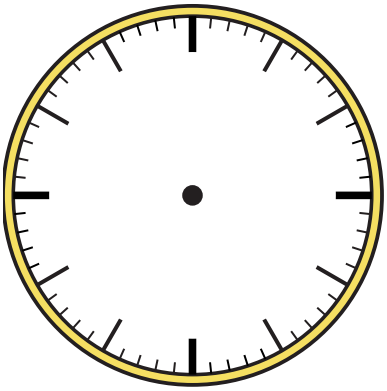

8) 1:30

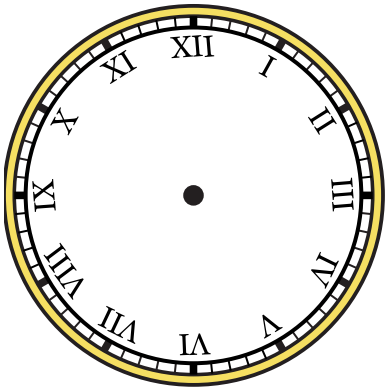

9) 4:00

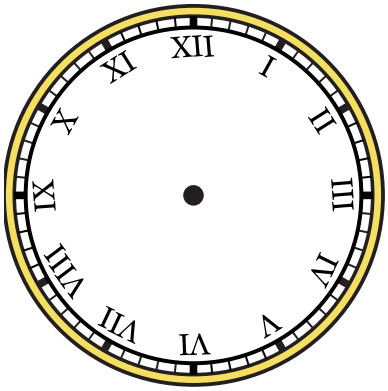

Creating Clocks Name: **Answer Key**

Draw the hour and minute hand on the clock so it represents the time shown.

1) 4:30

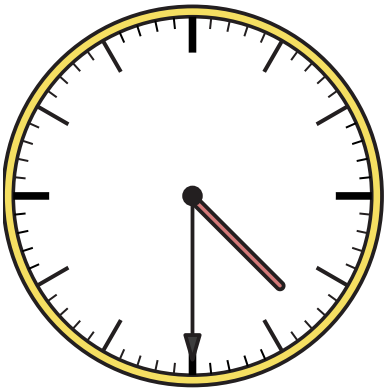

2)

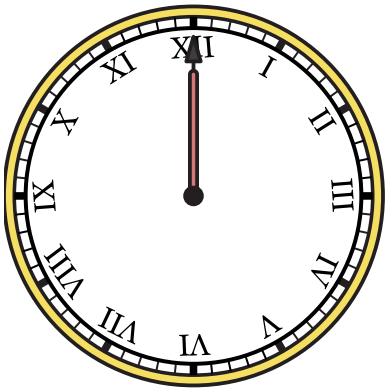

12:00

3) 2:15

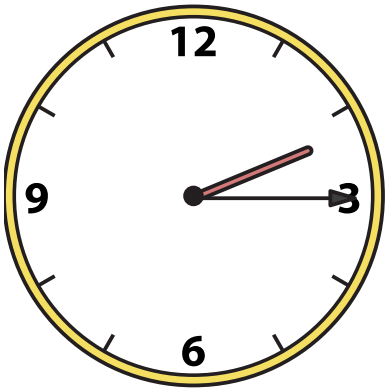

4) 8:00

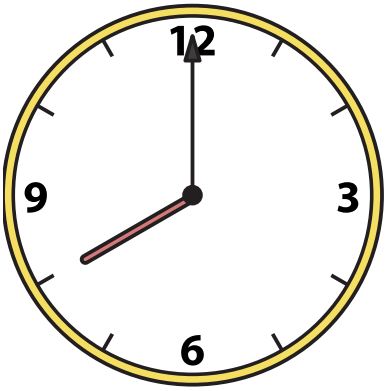

5) 9:15

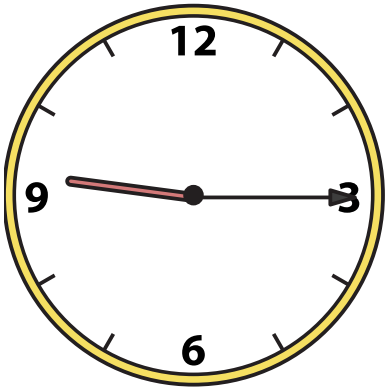

6) 8:45

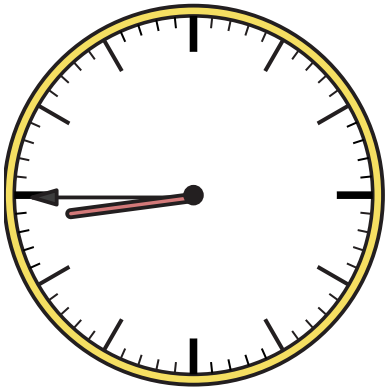

7) 7:15

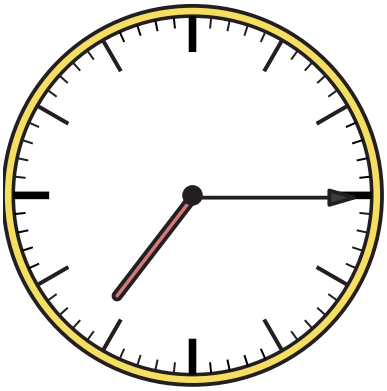

8) 1:30

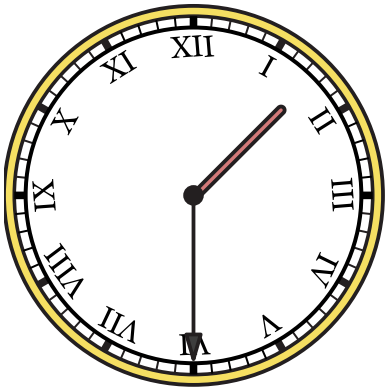

9) 4:00

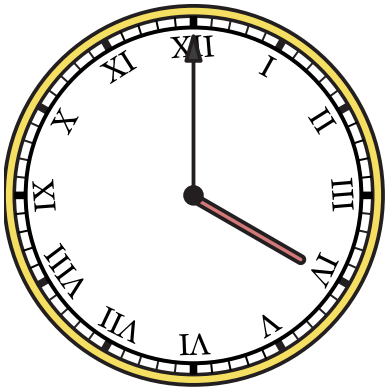

1-9	89	78	67	56	44	33	22	11	0